Grand Test – 4

SOCIAL STUDIES – 10th Class

Topic: Information Skills (Paper 2)

Star Batch

Star Batch

1.

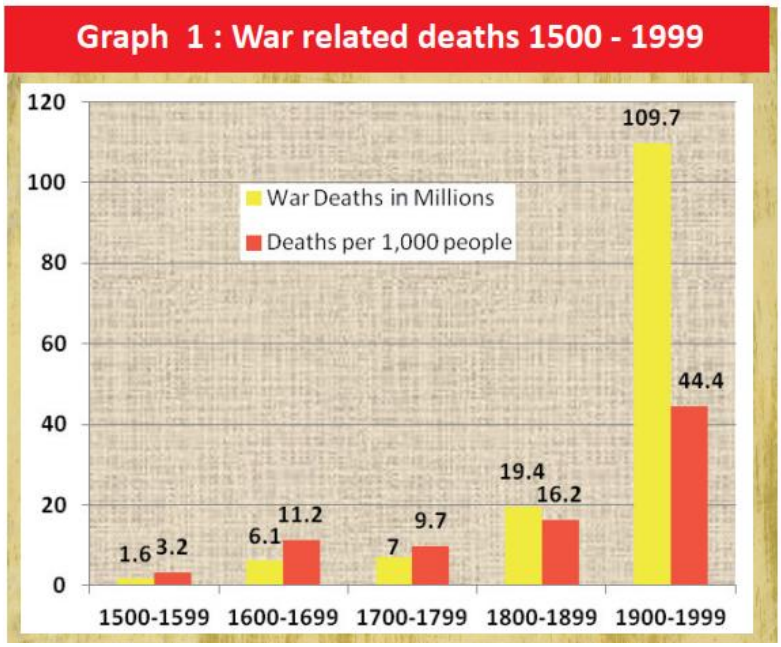

Read the following Bar graph and answer the below questions.

a) In 16th century war related deaths?

b) In 1900-1999, deaths per 1000 people?

c) Why the war deaths century by century increased?

d) This graph shows which period?

2.

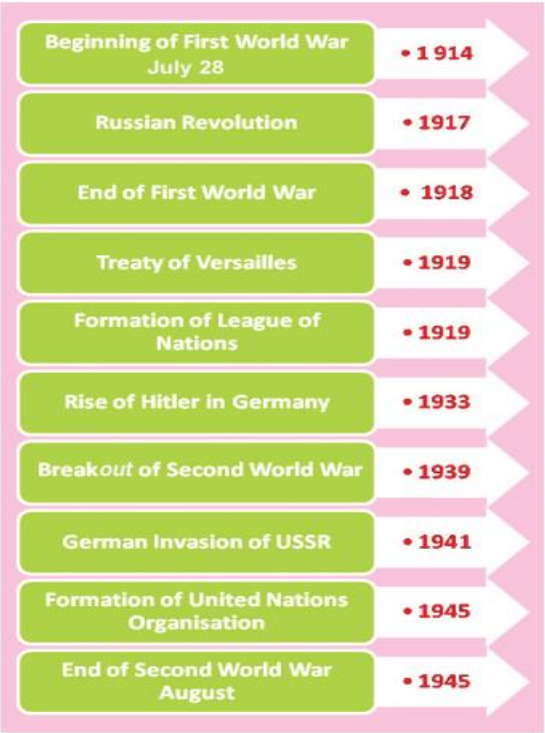

Read the following time line chart and answer the below questions.

a) In which year German attacked on USSR?

b) In which year UNO formed?

c) What was the incident took place in 1919?

d) First World War ended in which year?

3.

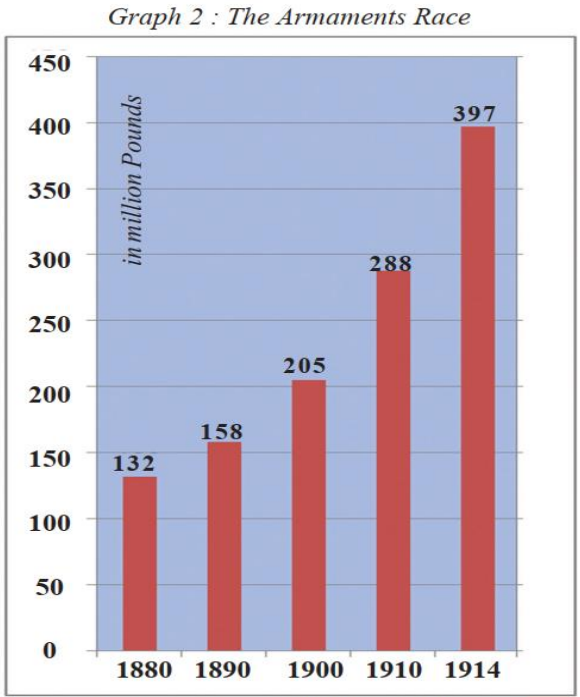

Read the following Bar graph and answer the below questions.

Military expenditure by great powers (Germany, Austria-Hungary, Great Britain, Russia, Italy and France 1880-1914 (source The Times Atlas of World History, London 1978)

a) This Bar graph shows which aspect?

b) In which year highest money spent on Arms?

c) How is the trend in spent money on Arms?

d) This graph shows which period?

4.

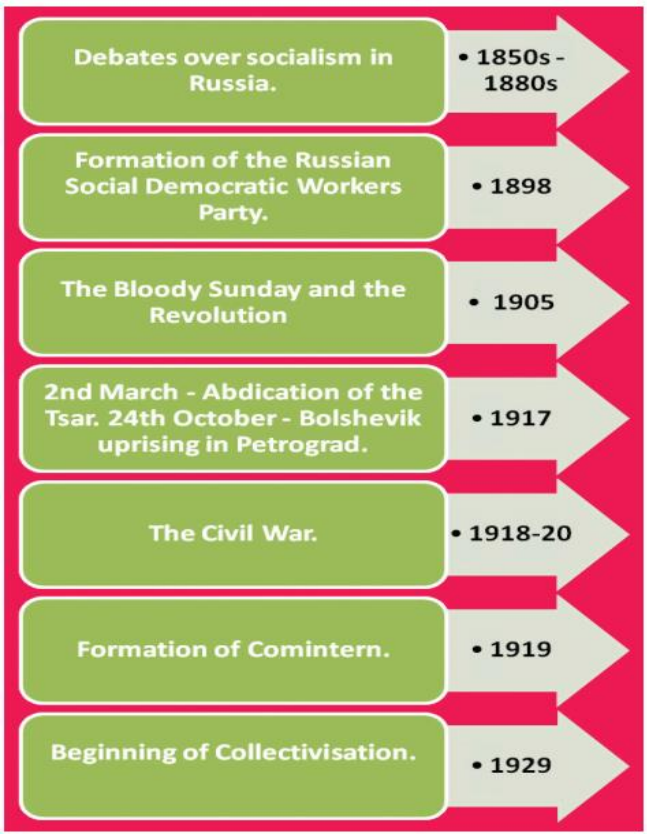

Read the following time line chart and answer the below questions.

a) The Bloody Sunday took place in which country?

b) When was of the Russian social Democratic workers party formed?

c) Comintern formed in Which Year?

d) The civil war period?

5.

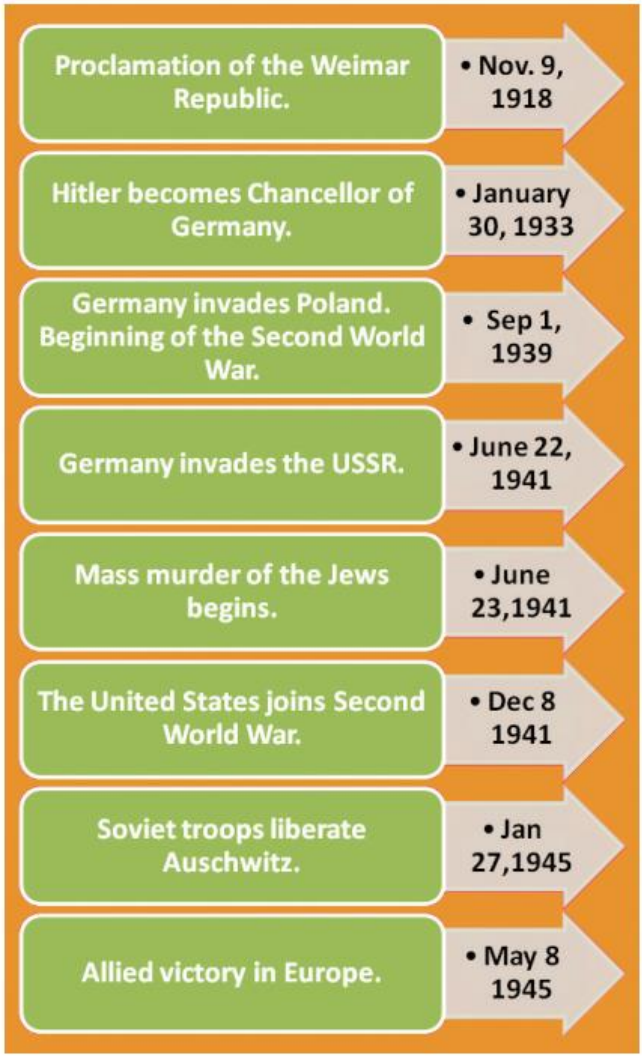

Read the following time line chart and answer the below questions.

a) Weimar Republic established in which Country?

b) Write any two incidents which are Held in 1941?

c) Finally which group got victory in World War II?

d) What is the immediate cause for World War II?

6.

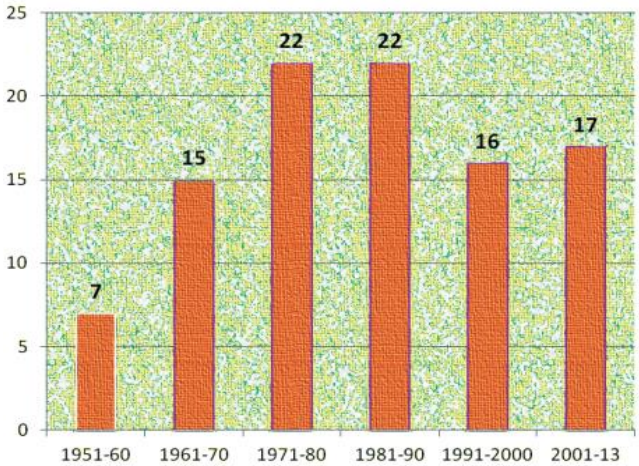

Graph 1 : Since the Constitution was adopted on 26th January 1950 till 2013 nearly 99 amendments were made.

Read the following Bar graph and answer the below questions.

a) In which period high number of Amendments held?

b) How many constitutional Amendments held during 1961-70?

c) In which period low number of Amendments held?

d) Which government made highest Constitution Amendments?

7.

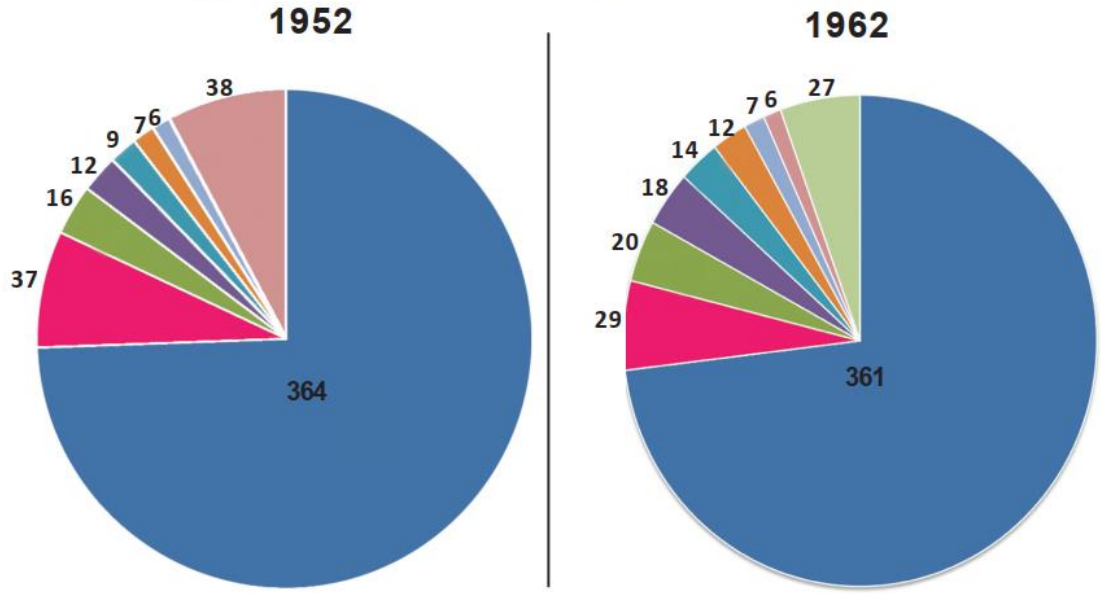

Graph 1 : Seat Share of various political parties in 1952 and 1962

Read the following Pie graph and answer the below questions.

Index of Political Parties (only those with more than 5 seats)

Indian National Congress	Socialist Party	Ganatantra Parishad	Indian National Congress	Swatantra Party	Dravida Munnetra Kazhagam
Independents	Kissan Majdoor Praja Party	Others	Communist Party of India	Jana Sangh	Socialist Party
Communist Party of India	Peoples Democratic Front		Independents	Praja Socialist Party	Others

a) This graph shows which aspect?
b) How many seats lose in 1962 by the Indian National congress than 1952?

8. Read the following Time line chart and answer the below questions.

Coalition Governments and some political parties from 1980's

Governing Parties (National Front 1989-1990)	Governing Parties (United Front 1996-1998)	Governing Parties (National Democratic Alliance 1998-2004)
JD; DMK; AGP; TDP ; Jammu & Kashmir National Conference (JKNC)	JKNC ; TDP; TMC; CPI; AGP; DMK; MGP; Samajwadi Party	JDU; SAD; AIADMK, JKNC; Trinamool Congress; Biju Janata Dal ; Shiva Sena ;
Supporting Parties	**Supporting Parties**	**Supporting Parties**
CPM; CPI, BJP	CPM	TDP

This is not a complete list of political parties that either supported for were part of the government. Often we have listed only those parties that had more 5 or MPs

a) The period of United Front government?

b) Which parties were part in National Front government?

c) TDP as supporting party, in which government?

d) This Pie chart shows which aspect?

9.

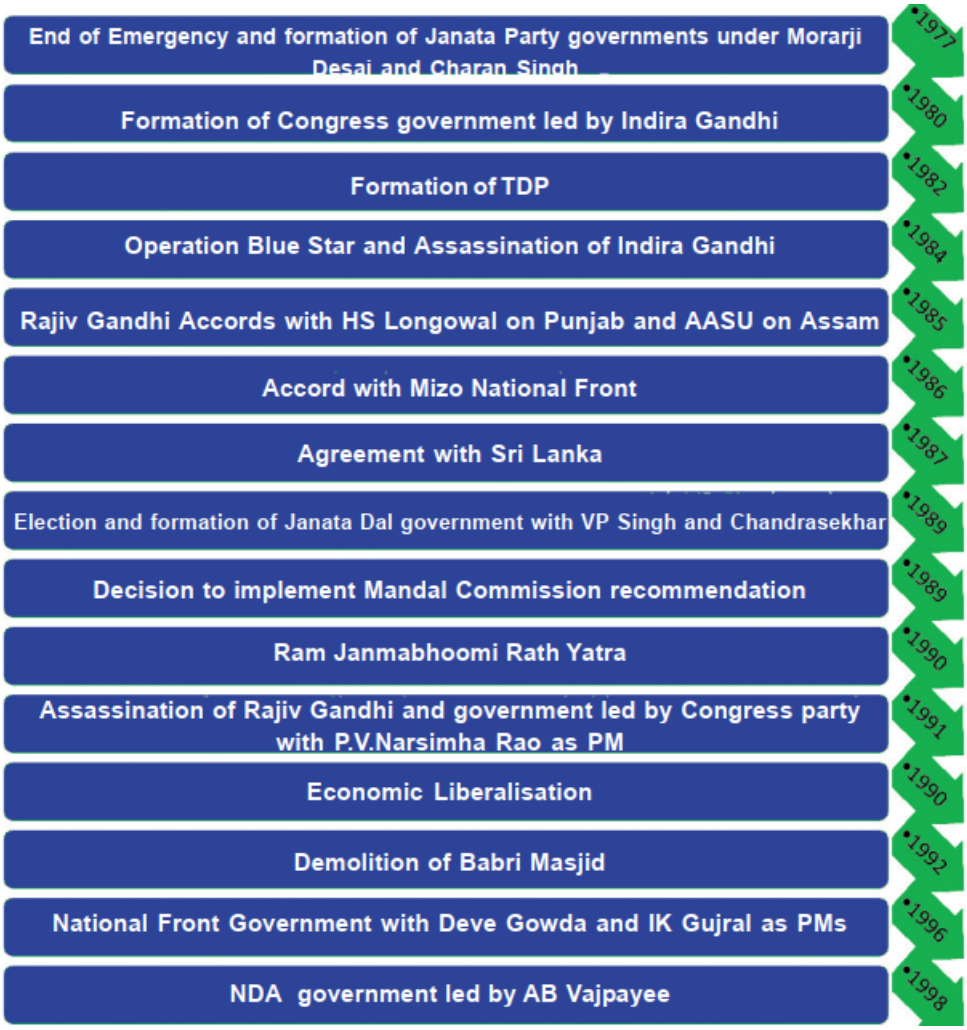

Read the following Time line chart and answer the below questions.

a) When formation of TDP was took place?

b) Which prime minister made agreement with Sri Lanka in 1987?

c) Who were the prime ministers during National front government?

d) Expand NDA.

10.

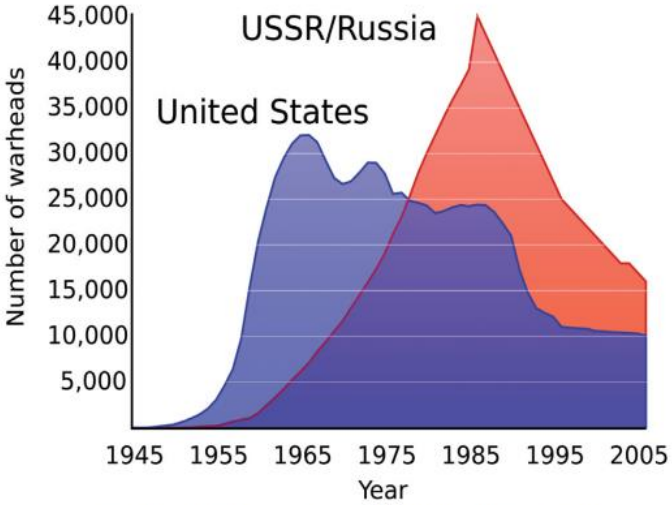

Graph 1 : US and USSR nuclear stockpiles

Read the following graph and comment on it.

11.

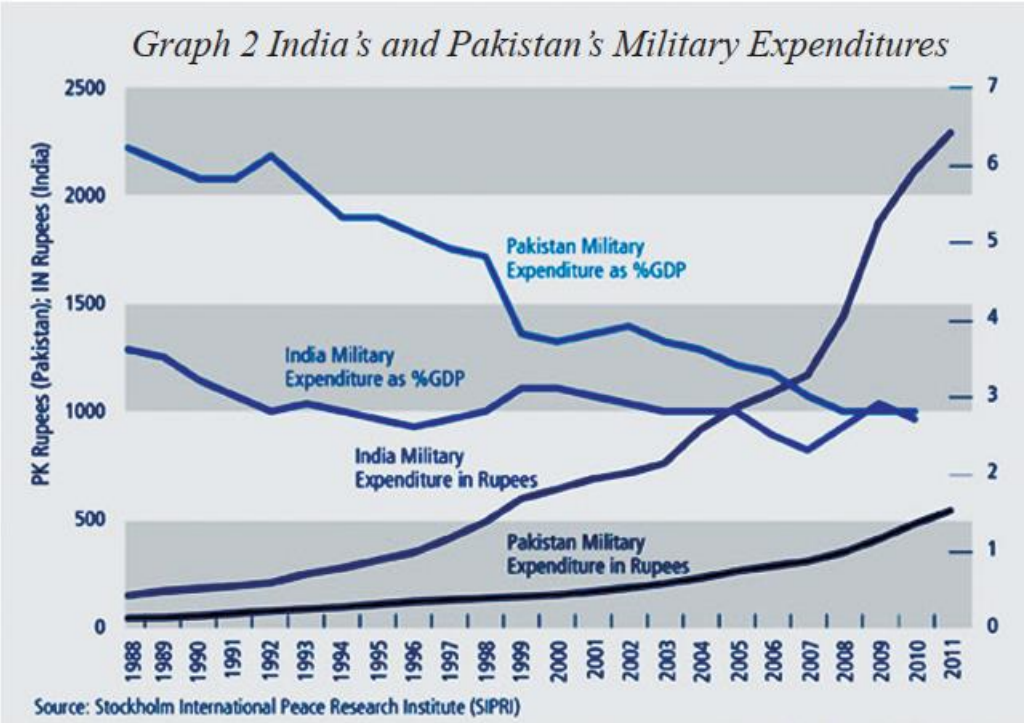

Read the following graph and comment on it.